# NSCAS

# NEBRASKA STUDENT-CENTERED ASSESSMENT SYSTEM

## NSCAS–Alternate Practice Test

### English Language Arts (NSCAS-AAELA) and Mathematics (NSCAS-AAM)

# Grade 7

## ADMINISTRATION MANUAL

Assessments for the Nebraska Student-Centered Assessment System are administered by the Nebraska Department of Education (NDE)
P.O. Box 94987 Lincoln, Nebraska 68509 (402) 314-3013

## GENERAL INTRODUCTION

The Nebraska Department of Education provides districts and schools with tools to assist in delivering focused instructional programs aligned to the state assessment system. These tools include Table of Specifications documents, administration manuals, and grade-specific practice tests. This practice test is a useful tool for Nebraska educators in the preparation of local instructional programs and the statewide NSCAS Alternate Assessment.

## PURPOSE AND USES

This practice test contains test questions (items) that have been written to align to the assessment extended indicators that are based on the Nebraska College- and Career-Ready Standards. The test questions provide examples of the types of questions that will appear on an operational NSCAS Alternate Assessment in ELA, mathematics, and science. All practice test questions have been through a rigorous review process to ensure alignment with the assessment extended indicators. The purpose of the practice test is to ensure that students and test administrators have the opportunity to become familiar with a variety of items and to confirm that each student has appropriate access to any accommodations needed prior to test day.

## DOK

In addition to being aligned to the extended indicators, the practice test items were also developed with a particular emphasis on cognitive complexity, or depth of knowledge (DOK). The DOK level is provided for each item in this practice test in the Administrator's Test Booklet information. DOK measures the level of cognitive demand required to complete an assessment item. The following descriptions show the expectations of the DOK levels in greater detail. NSCAS Alternate items are classified based on DOK stages—subsets of the four DOK levels. The stages include responding, reproducing, recalling at DOK 1, and basic reasoning at DOK 2.

- **Level 1, Stage 2** requires students to display the ability to copy, replicate, repeat, reenact, mirror, or match text.
- **Level 1, Stage 3** requires the ability to recite or recall facts or information.
- **Level 2, Stage 4** requires processing beyond recall and observation. This requires both comprehension and subsequent processing of text as well as making decisions on how to approach a problem. It also involves ordering and classifying text as well as identifying patterns, relationships, and main points.

## ITEM FORMAT

The NSCAS Alternate is composed of multiple-choice (MC) items to assess the student's mastery of the Nebraska College- and Career-Ready Extended Indicators. All MC items have three answer choices: two distractors and one correct answer. Distractors represent common misconceptions, incorrect logic, common misinterpretations, unsound reasoning, casual reading, etc. A correct response to an MC item is worth one point.

## DESCRIPTION OF PRACTICE TEST ITEMS

The practice tests contain the test administrator's directions for each item with the information outlined below. The practice tests are organized by content area in a given grade with the Administrator's Test Booklet for all items appearing first, followed by the Student Test Book at the end.

This information is provided to support the test administration process.
**LA_E.3.V.1** indicates the assigned indicator to which the item is aligned.
**Context Clues** indicates the focus of the skills in this domain.
**DOK Level 1, Stage 3** indicates the DOK level and stage.

| | |
|---|---|
| **Administrator's Test Booklet** | **Indicator #LA_E.3.V.1.a**<br>**Context Clues**<br>**DOK Level 1, Stage 3** |
| **Prepare** | • *Place student test page in front of the student.*<br>• *Call student's attention to the page.* |
| **SAY** | **Follow along as I read this sentence.** *Indicate.*<br>**The dog runs through the gate and down the sidewalk.**<br>**The word "gate" has a line under it.** *Indicate.* |
| **ASK** | **Which picture shows a "gate"?**<br>*Indicate (but do not read) answers.*<br>A. *a gate*<br>B. *a doghouse*<br>C. *a door* |

The text in italics is only for the Test Administrator and is *not* to be read aloud.

The text in bold print must be read aloud *word-for-word* by the Test Administrator.

Letters corresponding to response options are only on the Test Administrator's page.

This information appears only in the print-on-demand student test book. Test Administrators should instruct students to disregard this information if they ask.

NSCAS ALTERNATE — STUDENT TEST BOOK
Indicator #LA_E.3.V.1.a — **Question 1** — ELA Grade 3

The dog runs through the gate and down the sidewalk.

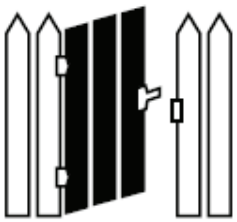

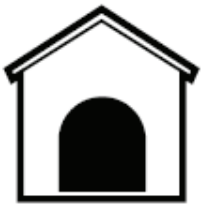

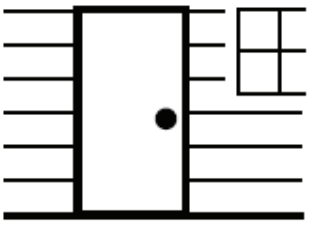

NSCAS

# NSCAS–ALTERNATE
# English Language Arts

| Administrator's Test Booklet | **Indicator LA_E.7.RP.6**<br>**Inferential Questions**<br>**DOK Level 2, Stage 4** |
|---|---|
| **Prepare** | • *Place student test page in front of the student.*<br>• *Call student's attention to the page.* |
| **SAY** | **Follow along as I read these sentences.** *Indicate.*<br>**Carlos told his sister, "Stop bugging me! I need to finish my book."** |
| **ASK** | **What does Carlos want his sister to do?**<br>*Indicate and read answers.*<br>A. **to leave him alone**<br>B. **to bring him something**<br>C. **to talk to him** |



## Question 1



Carlos told his sister, "Stop bugging me!
I need to finish my book."

**to leave him alone**

**to bring him something**

**to talk to him**

| Administrator's Test Booklet | Indicator LA_E.7.RI.1<br>Central Idea<br>DOK Level 2, Stage 4 |
|---|---|
| **Prepare** | • *Place student test page in front of the student.*<br>• *Call student's attention to the page.* |
| **SAY** | **Follow along as I read this paragraph.** *Indicate.*<br>**In the 1800s, people explored the western part of the United States. Lewis and Clark were two explorers. They were sent by President Thomas Jefferson. Jefferson hoped they would find an all-water route to the Pacific Ocean. They did not. On their trip, Lewis and Clark wrote about the many new plants and animals they saw.** |
| **ASK** | **What is the central idea of this paragraph?**<br>*Indicate and read answers.*<br>A. **people from the United States**<br>B. **the trip of Lewis and Clark**<br>C. **routes to the Pacific Ocean** |

NSCAS ALTERNATE
Indicator # LA_E.7.RI.1

## Question 2

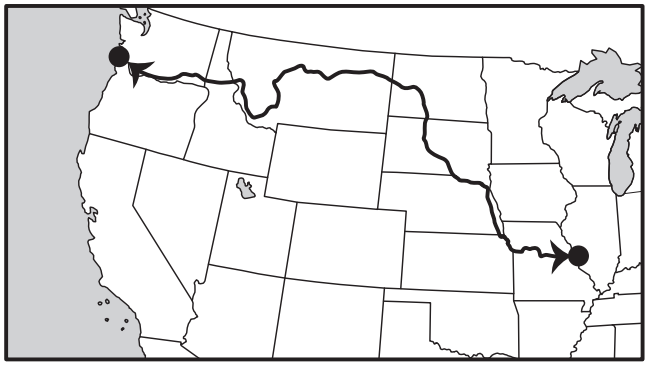

STUDENT TEST BOOK
ELA Grade 7

In the 1800s, people explored the western part of the United States. Lewis and Clark were two explorers. They were sent by President Thomas Jefferson. Jefferson hoped they would find an all-water route to the Pacific Ocean. They did not. On their trip, Lewis and Clark wrote about the many new plants and animals they saw.

**people from the United States**

**the trip of Lewis and Clark**

**routes to the Pacific Ocean**

| Administrator's Test Booklet | Indicator LA_E.7.RI.4<br>Text Structure<br>DOK Level 1, Stage 3 |
|---|---|
| **Prepare** | • *Place student test page in front of the student.*<br>• *Call student's attention to the page.* |
| **SAY** | **A student plays baseball. Here is a schedule that shows when the baseball games are at home and away.** *Indicate and read each row in the schedule.* |
| **ASK** | **What is the structure of the schedule?**<br>*Indicate and read answers.*<br>A. **compare and contrast**<br>B. **sequence of events**<br>C. **cause and effect** |



## Question 3



| Week 2 Games | |
|---|---|
| July 8 | home |
| July 10 | away |
| July 12 | home |

**compare and contrast**

**sequence of events**

**cause and effect**

| Administrator's Test Booklet | Indicator LA_E.7.RI.5<br>Development of Ideas<br>DOK Level 2, Stage 4 |
|---|---|
| **Prepare** | • *Place student test page in front of the student.*<br>• *Call student's attention to the page.* |
| **SAY** | **Follow along as I read this paragraph.** *Indicate.*<br>**Sea turtles live in the ocean. They have front flippers. These help the turtles swim. The turtles also have back flippers that help them turn. Sea turtles have a hard shell. It protects them from danger.** |
| **ASK** | **How does the reader know that a hard shell is good for a sea turtle?**<br>*Indicate and read answers.*<br>A. **It protects them from danger.**<br>B. **Sea turtles live in the ocean.**<br>C. **These help the turtles swim.** |



## Question 4

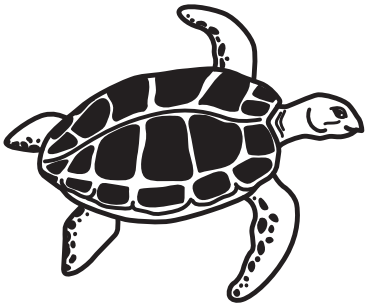

Sea turtles live in the ocean. They have front flippers. These help the turtles swim. The turtles also have back flippers that help them turn. Sea turtles have a hard shell. It protects them from danger.

**It protects them from danger.**

**Sea turtles live in the ocean.**

**These help the turtles swim.**

| Administrator's Test Booklet | Indicator LA_E.7.RI.6<br>Literal Questions<br>DOK Level 1, Stage 3 |
|---|---|
| **Prepare** | • *Place student test page in front of the student.*<br>• *Call student's attention to the page.* |
| **SAY** | **Follow along as I read this paragraph.** *Indicate.*<br>**Ants are attracted to sugar and other sweets. Ants leave their colony to search for food. As they walk, they drop a chemical that creates a smell. When ants find food, they follow the scented trails back to the colony.** |
| **ASK** | **What do ants use to go back to the colony?**<br>*Indicate and read answers.*<br>A. **leaves**<br>B. **sweets**<br>C. **trails** |



## Question 5



Ants are attracted to sugar and other sweets. Ants leave their colony to search for food. As they walk, they drop a chemical that creates a smell. When ants find food, they follow the scented trails back to the colony.

**leaves** **sweets** **trails**

| Administrator's Test Booklet | Indicator LA_E.7.V.1.a<br>Context Clues<br>DOK Level 2, Stage 4 |
|---|---|
| **Prepare** | • *Place student test page in front of the student.*<br>• *Call student's attention to the page.* |
| **SAY** | **Follow along as I read this story.** *Indicate.*<br>**It is a warm spring day. The air is still. Dark clouds expand to cover large areas of the sky. James hears a loud rumbling coming from a distant place. He decides to go inside.**<br>**The word "expand" is underlined.** *Indicate.* |
| **ASK** | **What does the word "expand" mean in this story?**<br>*Indicate and read answers.*<br>A. **shrink**<br>B. **increase**<br>C. **scatter** |

NSCAS ALTERNATE
Indicator # LA_E.7.V.1.a

**Question 6**

STUDENT TEST BOOK
ELA Grade 7

It is a warm spring day. The air is still. Dark clouds expand to cover large areas of the sky. James hears a loud rumbling coming from a distant place. He decides to go inside.

**shrink** **increase** **scatter**

| Administrator's Test Booklet | **Indicator LA_E.7.W.1.b**<br>**End Punctuation**<br>**DOK Level 2, Stage 4** |
|---|---|
| **Prepare** | • *Place student test page in front of the student.*<br>• *Call student's attention to the page.* |
| **SAY** | **Here are three sentences.** *Indicate.* |
| **ASK** | **Which sentence should end with a period?**<br>*Indicate and read answers without inflection.*<br>A. **He likes to make cookies __**<br>B. **Where are my new shoes __**<br>C. **How far is the walk to school __** |



## Question 7



**He likes to make cookies __**

**Where are my new shoes __**

**How far is the walk to school __**

| Administrator's Test Booklet | Indicator LA_E.7.W.6.b<br>Research a Topic<br>DOK Level 2, Stage 4 |
|---|---|
| **Prepare** | • *Place student test page in front of the student.*<br>• *Call student's attention to the page.* |
| **SAY** | **Jia is writing a report about how important regular exercise is for good health.** |
| **ASK** | **Which website would have the best facts for Jia's report?**<br>*Indicate and read answers.*<br>A. **one about getting a dog for exercise**<br>B. **one about the cost of exercise gyms**<br>C. **one about how exercise helps the heart** |



## Question 8



**one about getting a dog for exercise**

**one about the cost of exercise gyms**

**one about how exercise helps the heart**

NSCAS

# NSCAS–ALTERNATE MATHEMATICS

| Administrator's Test Booklet | **Indicator MA_E.7.N.2.a**<br>**Subtract Fractions**<br>**DOK Level 2, Stage 4** |
|---|---|
| **Prepare** | • *Place student test page in front of the student.*<br>• *Call student's attention to the page.* |
| **SAY** | **Here is the equation seven-ninths minus three-ninths equals "blank."**<br>*Indicate.* |
| **ASK** | **What is the answer to seven-ninths minus three-ninths?**<br>*Indicate and read answers.*<br>A. **two-ninths**<br>B. **four-ninths**<br>C. **ten-ninths** |



## Question 1



$$\frac{7}{9} - \frac{3}{9} = \_\_\_\_$$

$\frac{2}{9}$ $\frac{4}{9}$ $\frac{10}{9}$

| Administrator's Test Booklet | Indicator MA_E.7.R.1.b<br>Proportional Relationships<br>DOK Level 2, Stage 4 |
|---|---|
| **Prepare** | • *Place student test page in front of the student.*<br>• *Call student's attention to the page.* |
| **SAY** | **Here is a table that shows the cost of tickets.** *Indicate and read the first row in the table.*<br>**One ticket costs ten dollars.** *Indicate.*<br>**Two tickets cost twenty dollars.** *Indicate.* |
| **ASK** | **How much do three tickets cost?**<br>*Indicate and read answers.*<br>A. **thirteen dollars**<br>B. **thirty dollars**<br>C. **thirty-three dollars** |



## Question 2



| Number of Tickets | Total Cost |
|---|---|
| 1 | $10 |
| 2 | $20 |
| 3 | ? |

**$13** **$30** **$33**

| Administrator's Test Booklet | **Indicator MA_E.7.A.1.c**<br>**One-Step Equations**<br>**DOK Level 2, Stage 4** |
|---|---|
| **Prepare** | • *Place student test page in front of the student.*<br>• *Call student's attention to the page.* |
| **SAY** | **Here is the equation seven times *n* equals seven hundred.** *Indicate.* |
| **ASK** | **What is the value of *n*?**<br>*Indicate and read answers.*<br>A. **one**<br>B. **ten**<br>C. **one hundred** |

NSCAS ALTERNATE
Indicator # MA_E.7.A.1.c

**Question 3**

STUDENT TEST BOOK
Mathematics Grade 7

$$7n = 700$$

**1** **10** **100**

| Administrator's Test Booklet | **Indicator MA_E.7.A.1.d**<br>**Distributive Property**<br>**DOK Level 2, Stage 4** |
|---|---|
| **Prepare** | • *Place student test page in front of the student.*<br>• *Call student's attention to the page.* |
| **SAY** | **Here are expressions that show the distributive property.** *Indicate.*<br>**Six times the quantity five plus one** (*indicate*) **is the same as six times five plus six times one** (*indicate*)**.** |
| **ASK** | **Which expression is also the same?**<br>*Indicate and read answers.*<br>A. **six plus one**<br>B. **twelve plus six**<br>C. **thirty plus six** |

NSCAS ALTERNATE
Indicator # MA_E.7.A.1.d

## Question 4

STUDENT TEST BOOK
Mathematics Grade 7

$$6(5 + 1)$$

$$(6 \times 5) + (6 \times 1)$$

**6 + 1** **12 + 6** **30 + 6**

| Administrator's Test Booklet | **Indicator MA_E.7.A.1.e**<br>**One-Step Inequalities**<br>**DOK Level 1, Stage 2** |
|---|---|
| **Prepare** | • *Place student test page in front of the student.*<br>• *Call student's attention to the page.* |
| **SAY** | **Here is the inequality two *n* is greater than six.** *Indicate.*<br>**Here is a number line that shows the answers for two *n* is greater than six.** *Indicate.* |
| **ASK** | **Which number line shows the answers for two *n* is greater than six?**<br>*Indicate (but do not read) answers.*<br>A. *number line A*<br>B. *number line B*<br>C. *number line C* |

NSCAS ALTERNATE
Indicator # MA_E.7.A.1.e

**Question 5**

STUDENT TEST BOOK
Mathematics Grade 7

$2n > 6$

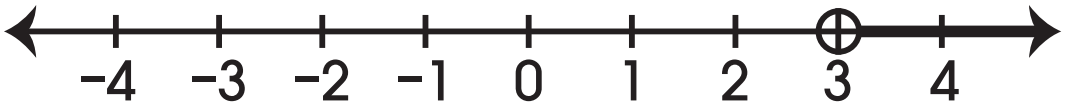


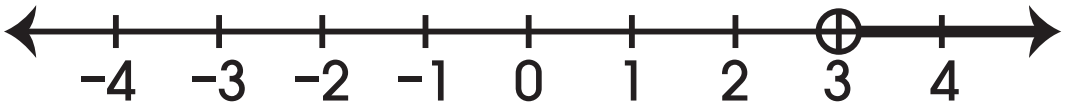


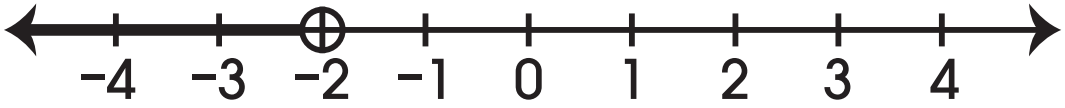


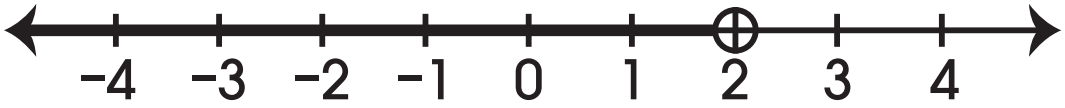

| Administrator's Test Booklet | Indicator MA_E.7.A.2.a<br>Identify Equations<br>DOK Level 1, Stage 3 |
|---|---|
| **Prepare** | • *Place student test page in front of the student.*<br>• *Call student's attention to the page.* |
| **SAY** | **Follow along as I read these sentences.** *Indicate.*<br>**The farmer has fifteen pigs in the barn. He brings ten cows into the barn. There are now twenty-five animals in the barn.** |
| **ASK** | **Which equation matches the sentences?**<br>*Indicate and read answers.*<br>A. **fifteen plus twenty-five equals forty**<br>B. **fifteen plus ten equals twenty-five**<br>C. **ten plus twenty-five equals thirty-five** |



## Question 6



The farmer has 15 pigs in the barn. He brings 10 cows into the barn. There are now 25 animals in the barn.

**15 + 25 = 40**

**15 + 10 = 25**

**10 + 25 = 35**

| Administrator's Test Booklet | **Indicator MA_E.7.G.2.a**<br>**Locate Vertices on a Triangle**<br>**DOK Level 1, Stage 3** |
|---|---|
| **Prepare** | • *Place student test page in front of the student.*<br>• *Call student's attention to the page.* |
| **SAY** | **Here is a triangle on a coordinate grid.** *Indicate.*<br>**Here is point R.** *Indicate.* |
| **ASK** | **What is the location of point R?**<br>*Indicate and read answers.*<br>A. **zero, one**<br>B. **two, five**<br>C. **three, four** |

NSCAS ALTERNATE
Indicator # MA_E.7.G.2.a

## Question 7

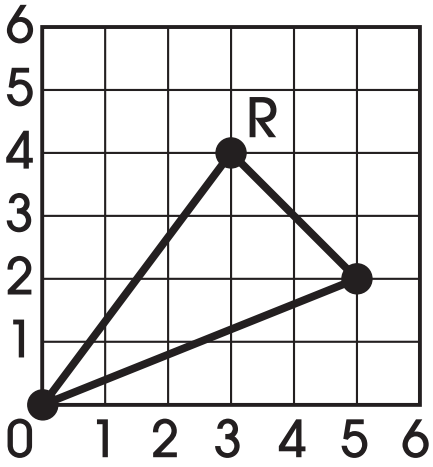

STUDENT TEST BOOK
Mathematics Grade 7

**(0, 1)** **(2, 5)** **(3, 4)**

| Administrator's Test Booklet | **Indicator MA_E.7.G.3.c**<br>**Radius**<br>**DOK Level 1, Stage 2** |
|---|---|
| **Prepare** | • *Place student test page in front of the student.*<br>• *Call student's attention to the page.* |
| **SAY** | **This line shows the radius of the circle.** *Indicate.* |
| **ASK** | **Which circle has a line that shows the radius?**<br>*Indicate (but do not read) answers.*<br>A. *circle A*<br>B. *circle B*<br>C. *circle C* |

NSCAS ALTERNATE
Indicator # MA_E.7.G.3.c

**Question 8**

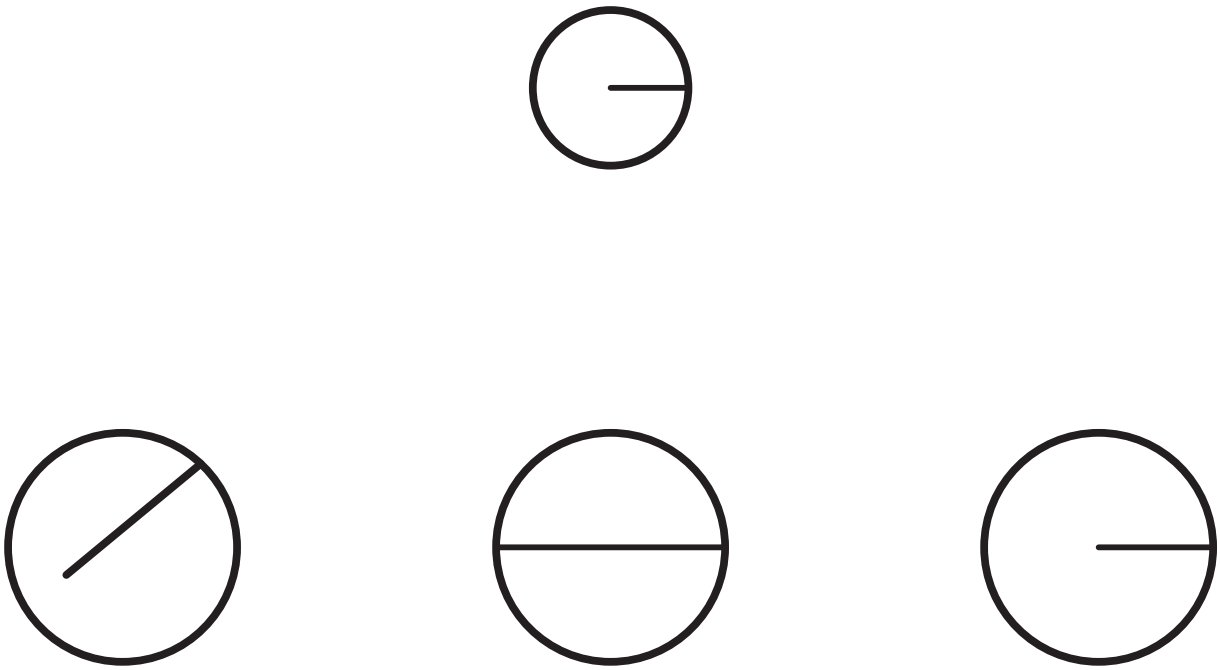

STUDENT TEST BOOK
Mathematics Grade 7

# NSCAS–Alternate

## Grade 7
## Practice Administration Manual

Copyright © 2024 by the Nebraska Department of Education
No part of this publication may be reproduced or distributed in any form or by any means, or stored in a database or retrieval system, without the prior written permission of the publisher.

NSCAS NEBRASKA STUDENT-CENTERED ASSESSMENT SYSTEM

# NSCAS–Alternate Practice Test

## English Language Arts (NSCAS-AAELA) and Mathematics (NSCAS-AAM)

# STUDENT TEST BOOKLET

# Grade 7

Assessments for the Nebraska Student-Centered Assessment System are administered by the Nebraska Department of Education (NDE)
P.O. Box 94987 Lincoln, Nebraska 68509 (402) 314-3013

NSCAS

# NSCAS–ALTERNATE
# English Language Arts

## Question 1



Carlos told his sister, “Stop bugging me!
I need to finish my book.”

**to leave him alone**

**to bring him something**

**to talk to him**

## Question 2

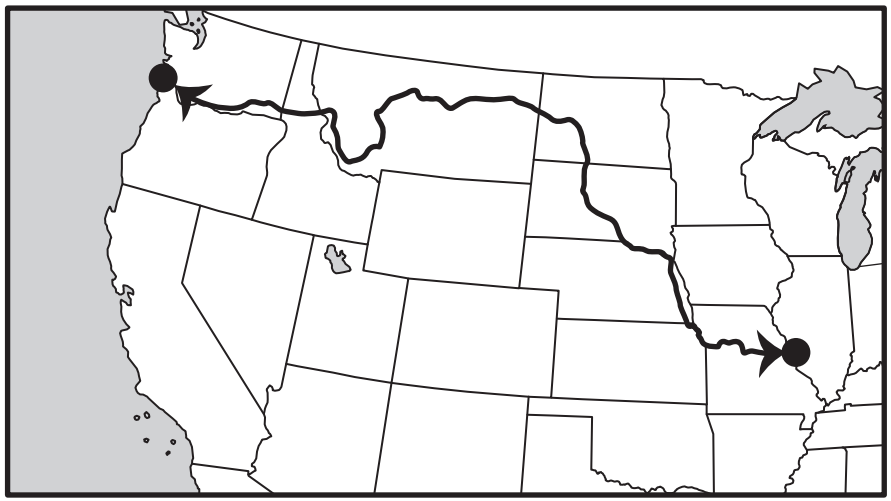

In the 1800s, people explored the western part of the United States. Lewis and Clark were two explorers. They were sent by President Thomas Jefferson. Jefferson hoped they would find an all-water route to the Pacific Ocean. They did not. On their trip, Lewis and Clark wrote about the many new plants and animals they saw.

**people from the United States**

**the trip of Lewis and Clark**

**routes to the Pacific Ocean**

## Question 3



| Week 2 Games | |
|---|---|
| July 8 | home |
| July 10 | away |
| July 12 | home |

**compare and contrast**

**sequence of events**

**cause and effect**

## Question 4

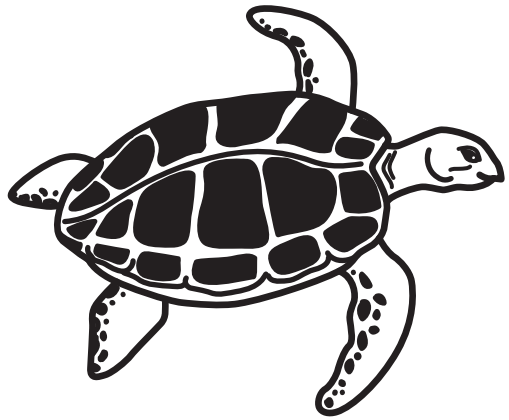

Sea turtles live in the ocean. They have front flippers. These help the turtles swim. The turtles also have back flippers that help them turn. Sea turtles have a hard shell. It protects them from danger.

**It protects them from danger.**

**Sea turtles live in the ocean.**

**These help the turtles swim.**

## Question 5



Ants are attracted to sugar and other sweets. Ants leave their colony to search for food. As they walk, they drop a chemical that creates a smell. When ants find food, they follow the scented trails back to the colony.

**leaves** **sweets** **trails**

## Question 6



It is a warm spring day. The air is still. Dark clouds <u>expand</u> to cover large areas of the sky. James hears a loud rumbling coming from a distant place. He decides to go inside.

**shrink** **increase** **scatter**

## Question 7



**He likes to make cookies __**

**Where are my new shoes __**

**How far is the walk to school __**

## Question 8



**one about getting a dog for exercise**

**one about the cost of exercise gyms**

**one about how exercise helps the heart**

NSCAS

# NSCAS–ALTERNATE MATHEMATICS

## Question 1



$$\frac{7}{9} - \frac{3}{9} = \_\_\_\_$$

$\frac{2}{9}$

$\frac{4}{9}$

$\frac{10}{9}$

## Question 2



| Number of Tickets | Total Cost |
|---|---|
| 1 | $10 |
| 2 | $20 |
| 3 | ? |

**$13** **$30** **$33**

## Question 3



$$7n = 700$$

**1** **10** **100**

## Question 4



$$6(5 + 1)$$

$$(6 \times 5) + (6 \times 1)$$

**6 + 1** **12 + 6** **30 + 6**

## Question 5



$2n > 6$

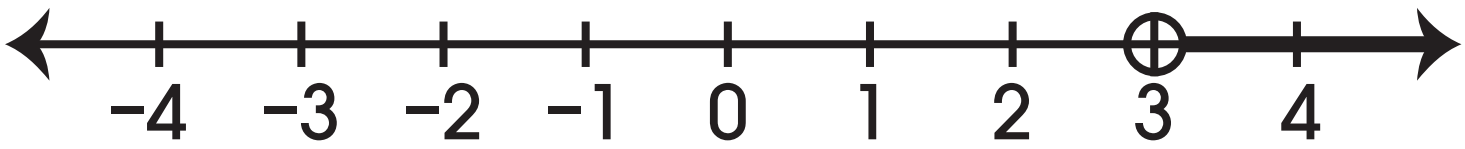


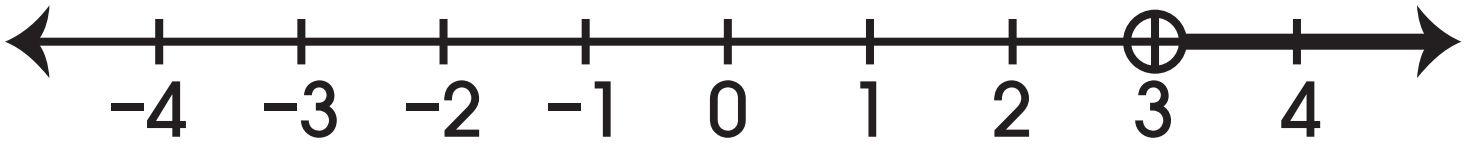


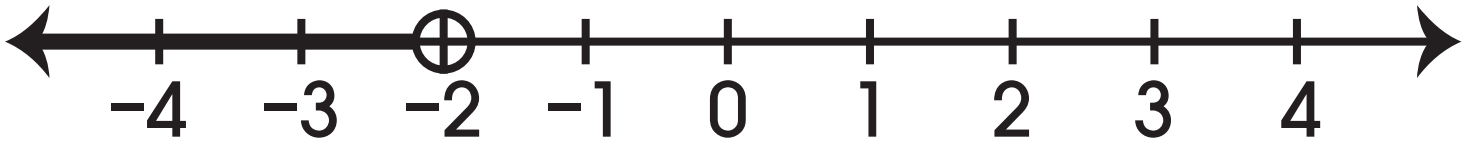


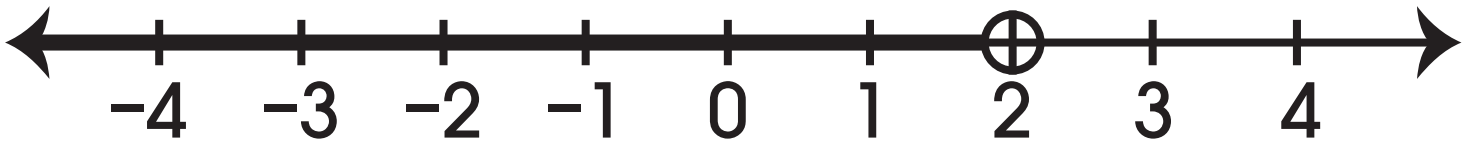

## Question 6



The farmer has 15 pigs in the barn. He brings 10 cows into the barn. There are now 25 animals in the barn.

**15 + 25 = 40**

**15 + 10 = 25**

**10 + 25 = 35**

## Question 7



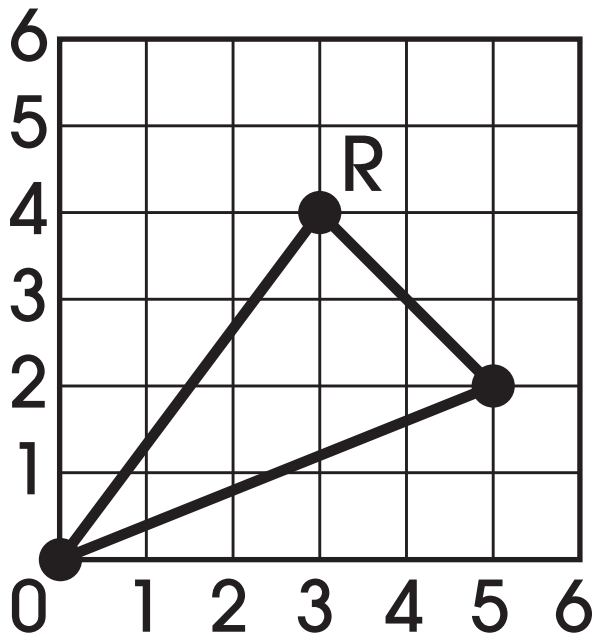


**(0, 1)** **(2, 5)** **(3, 4)**

## Question 8



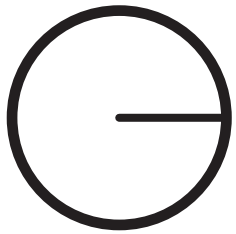

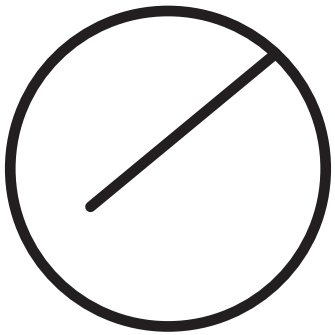

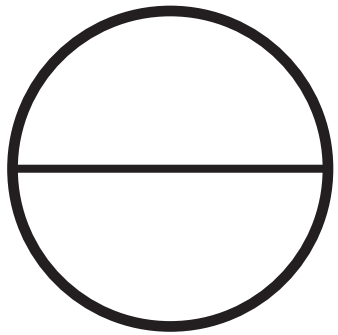

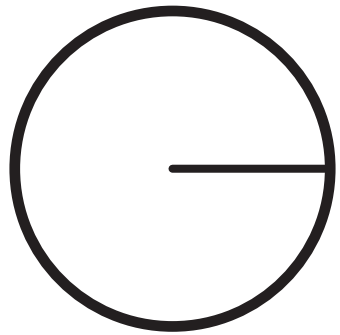

# NSCAS–Alternate

## Grade 7
## Student Practice Test Booklet

Copyright © 2024 by the Nebraska Department of Education
No part of this publication may be reproduced or distributed in any form or by any means, or stored in a database or retrieval system, without the prior written permission of the publisher.